Name: Date:

Weather to Climate Investigation: Maximum Temperature

Guiding Questions:

• What are the historical and current weather patterns or events for a location in the United States?

• What are the long-term weather (i.e. climate) patterns for this location?

Definitions:

• ***Weather*** *is the mix of events (precipitation, humidity, temperature, etc.) that happen over a short period of time (minutes to months) in a specific location.*

• ***Climate*** *is the long-term pattern of weather in a particular area. This is often measured as the average weather over a period of time.*

• ***Maximum Temperature*** *is the highest temperature recorded on a particular day.*

Conduct the Investigation:

Location	Latitude	Longitude
Boise, ID	*44.14*	*-115.63*

1)

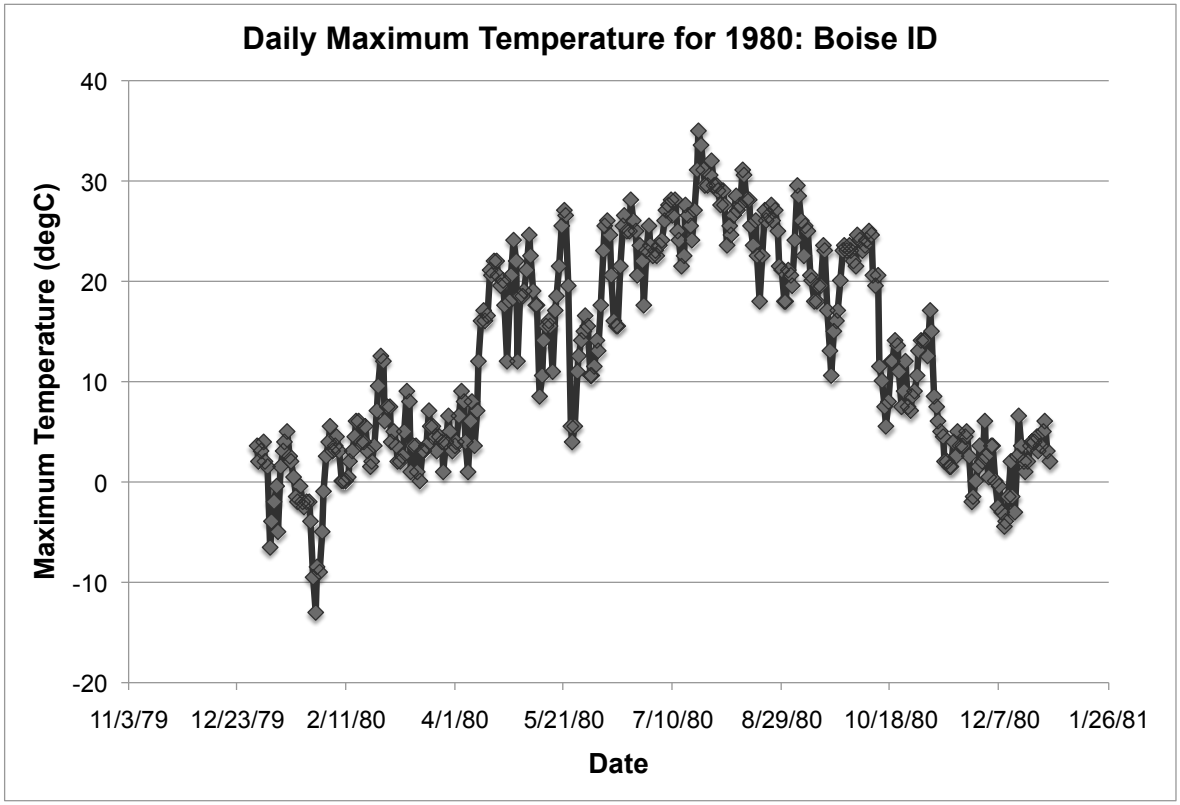

The graph below shows daily maximum temperature data for the year 1980. You will use the graph to analyze and interpret data and to prepare you for a climate investigation.

Student Climate Data. University of New Hampshire. 2014

1) In Boise, in 1980, which month had the highest maximum daily temperature? How hot was it? Make an estimate of the highest temperature in 1980.

2) Which month had the lowest maximum daily temperature? How cold was it? Make an estimate of the lowest temperature in 1980.

3) How would you describe the overall temperature pattern for 1980?

4) Make a prediction: do you think the overall temperature pattern is similar or different from year to year? (i.e. will the temperature in 1981 look the same as the temperature in 1980?).

5)

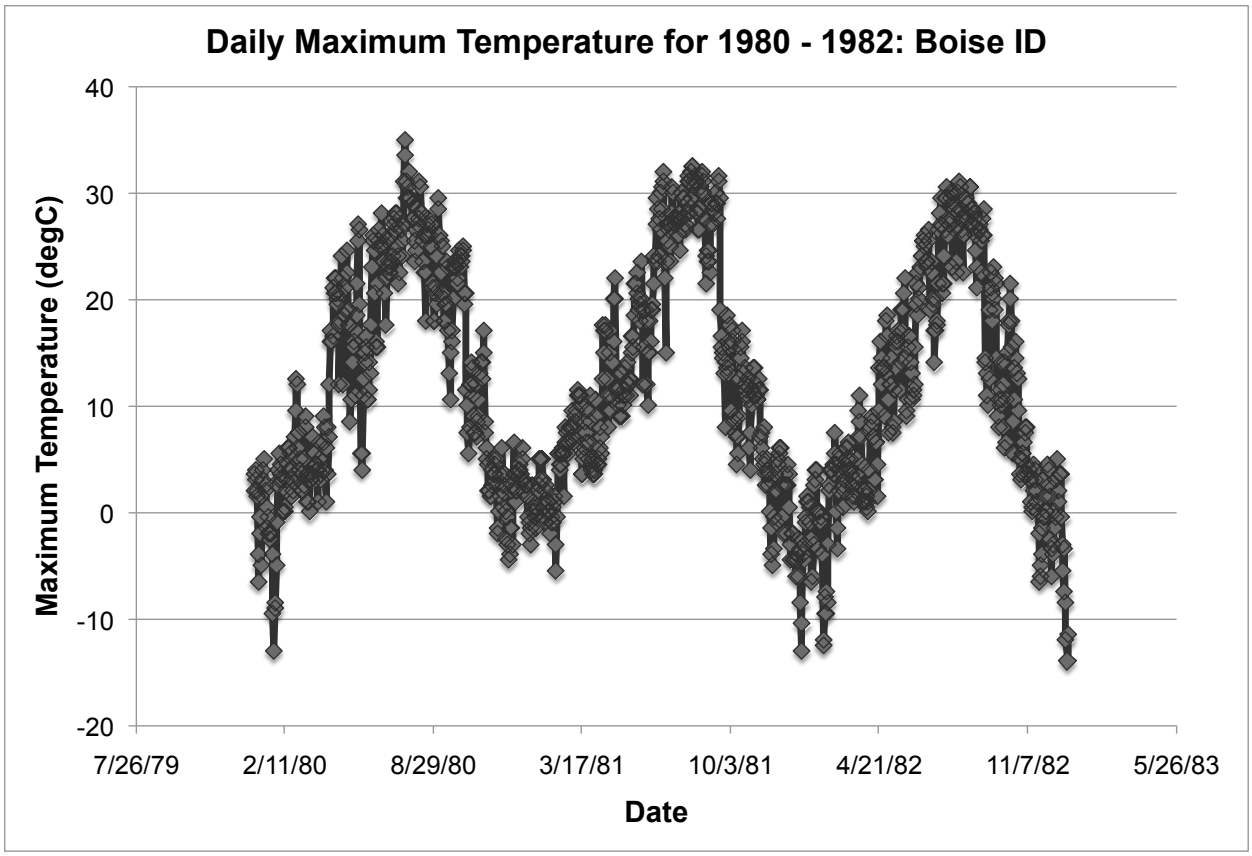

Now look at a graph of 3 years of maximum temperature data.

6) Do the data support your prediction? Explain using data from the graph.

7)

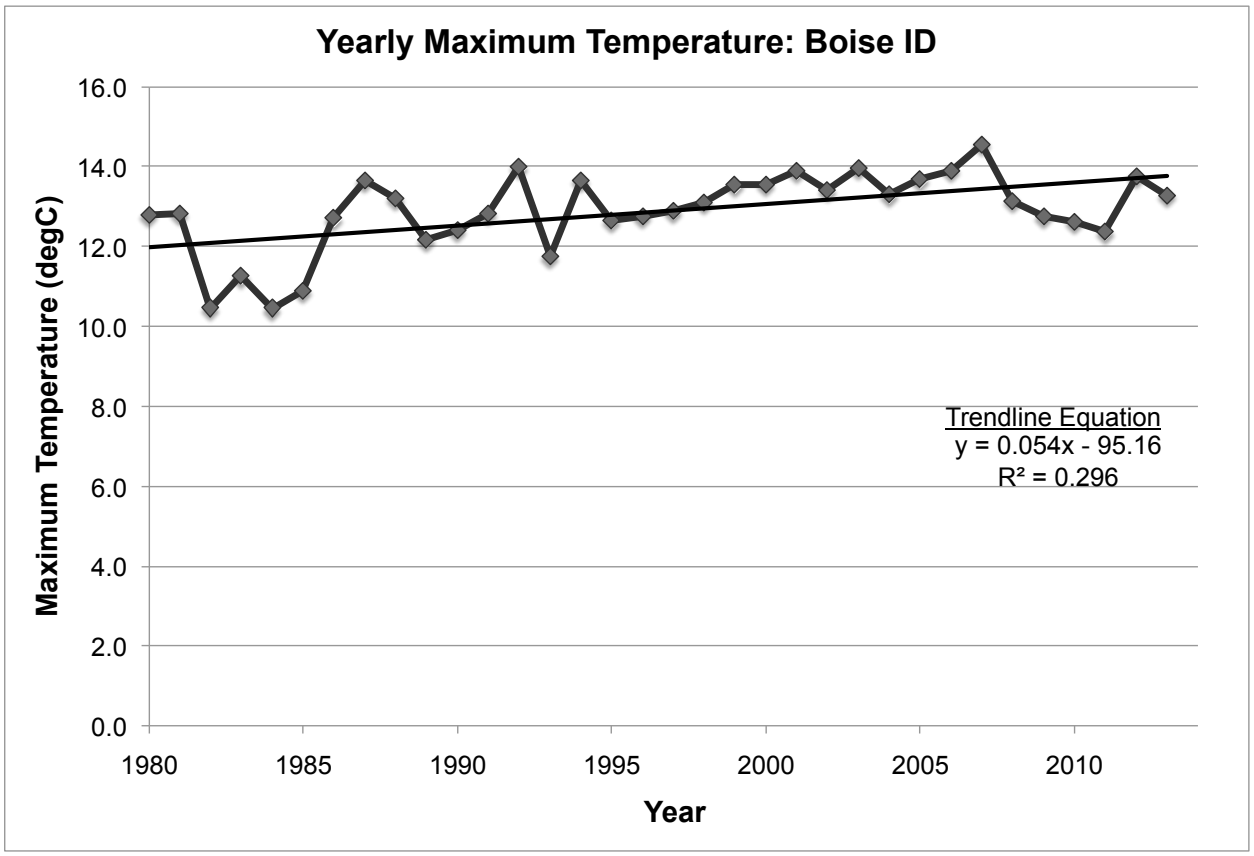

Will these weather patterns remain the same over time? One way to find out is to display the yearly averages (the daily weather data averaged over each year), which illustrates how the climate in an area may be changing over time. By averaging the daily weather data, an entire year's worth of daily weather data is summarized with a single number. On the next page is a graph of the yearly average temperature from 1980 to 2013.

8) What is the range of yearly average temperature from 1980 to 2013?

9) Using the trendline to help you, do you observe a trend in temperature over time? Is the temperature increasing, decreasing or remaining the same? Support your response with specific evidence displayed in the graph. (*A **trendline** is the line showing the general direction of the data, its equation is displayed on the graph*).

10) Make a prediction: Do you expect this trend to continue over time? How might the climate change in this area in 100 years? Provide some evidence that supports your prediction.

11) Ask a question: What questions do you have about weather and/or climate following an initial exploration of one site?